Name: _____

Bar Charts

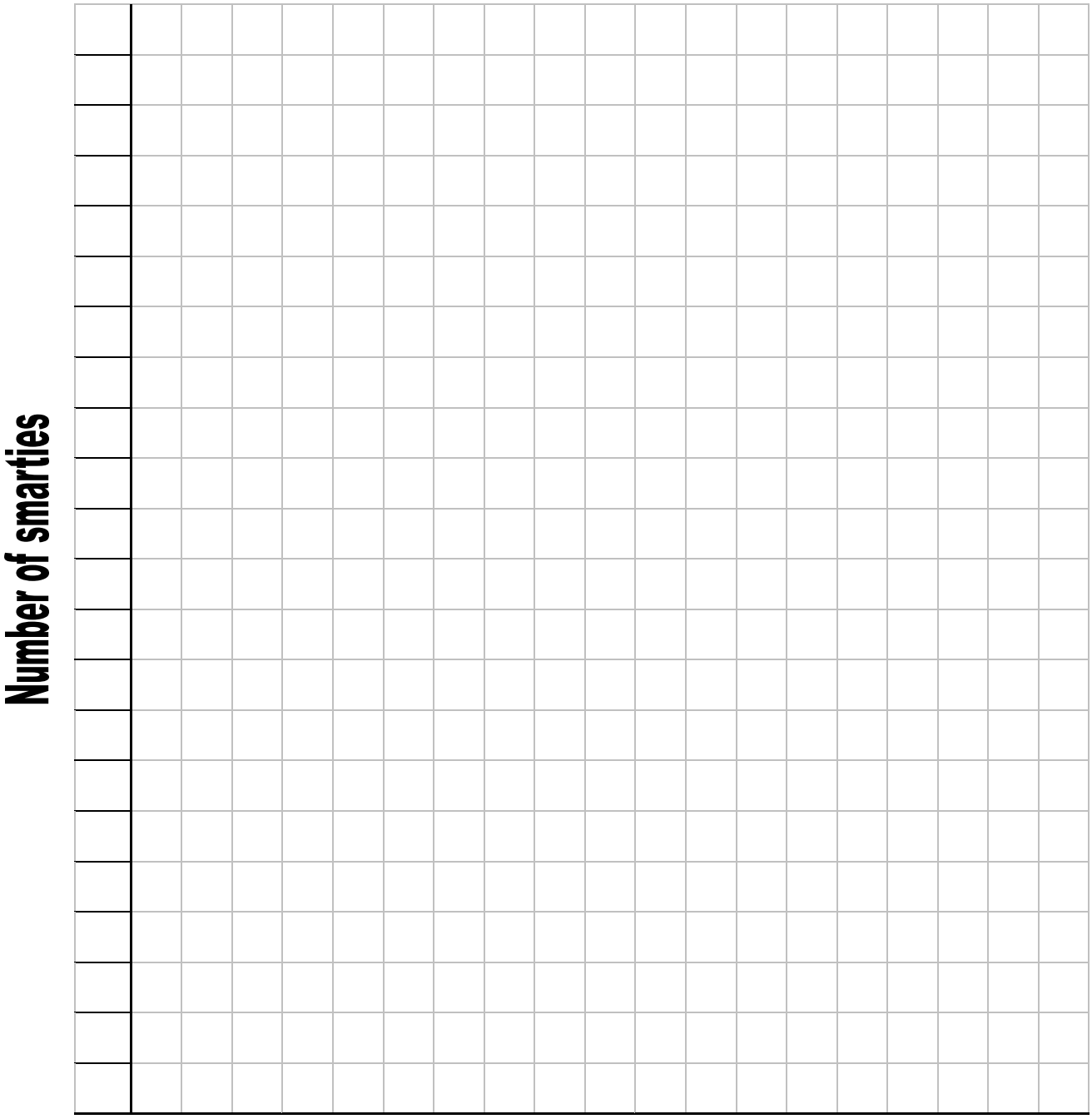

1. Draw a **large** bar chart to show the number of Smarties in each colour.

- Give your chart a **title.**
- Use a ruler and coloured pens.
- Draw a scale on the **vertical axis**.
- Label each bar of your chart.

2. Use the bar chart to help you write three sentences about the Smarties.

e.g. The most common colour in my tube of Smarties was _____

a. _____

b. _____

c. _____

HD1/E2.1 E3.1 Extract numerical information from lists, tables & diagrams. **HD1/E2.5 E3.4** Organise & represent information in different ways

This resource accompanies 'Smarties investigation' available at http://www.skillsworkshop.org/hd/hde1l1smarties.pdf

Name: _____

Pictograms

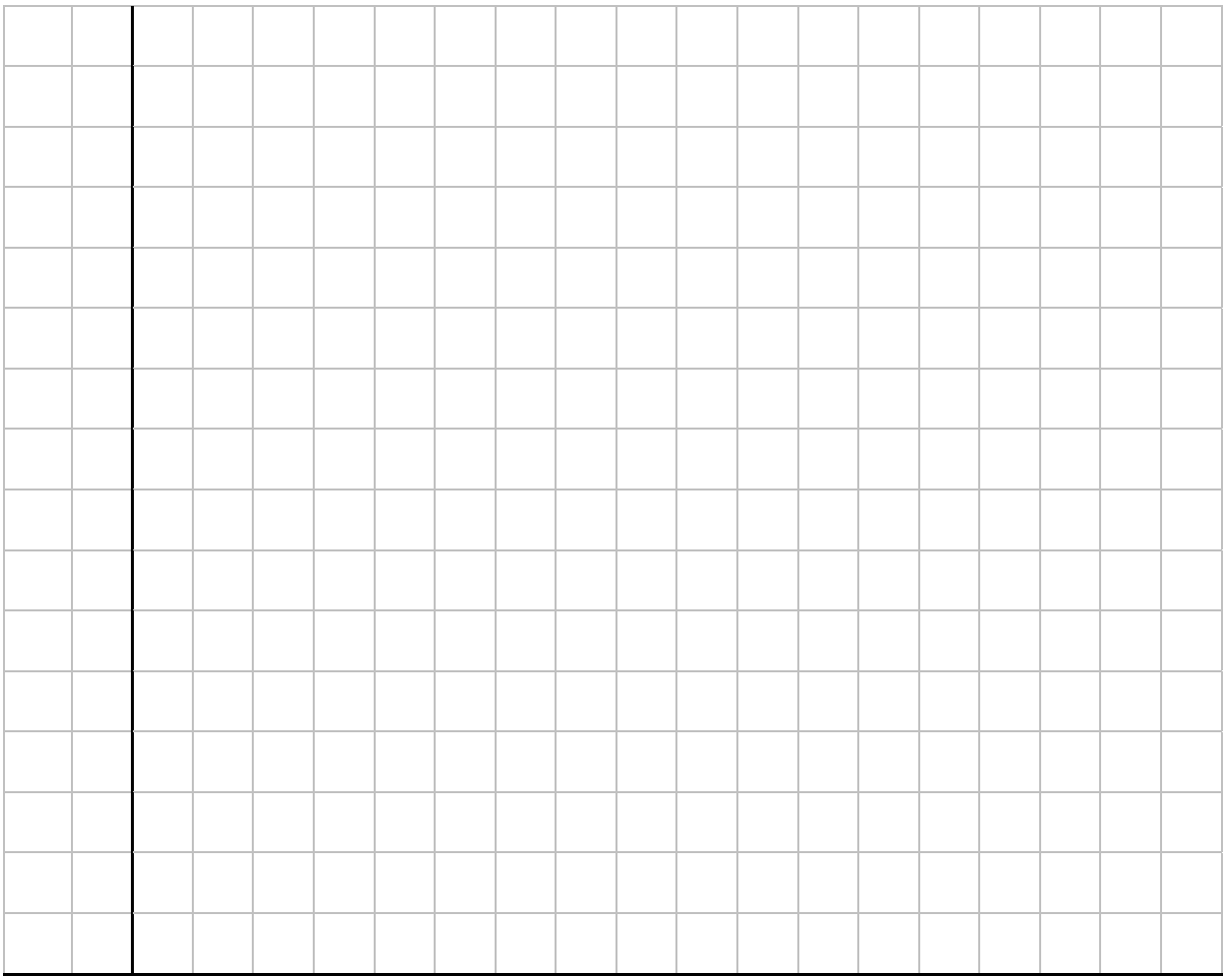

KEY

☐ = _____ Smarties

1. Draw a pictogram to show the number of Smarties in each colour.
   - Give your pictogram a **title.**
   - Choose on a sensible picture to use.
   - Decide how many Smarties are represented by each picture.
   - Complete the **key.**
   - **Label** the pictogram.

2. Use the pictogram to help you write three sentences about the Smarties.

e.g. The least common colour in my tube of Smarties was _____

*a.*_____

b. _____

c. _____

HD1/E2.1 E3.1 Extract numerical information from lists, tables & diagrams. **HD1/E2.5 E3.4** Organise & represent information in different ways

This resource accompanies 'Smarties investigation' available at http://www.skillsworkshop.org/hd/hde1l1smarties.pdf